For Miss Jackson/Mrs Brotherton's Maths group
Tuesday 5th May 2020

WALT: Use inverse operations to check calculations.

ANSWERS

1.

Ron wants to check this addition calculation.

320 + 719 = 1,039

Circle the subtractions that can be used to check Ron's addition.

1,039 – 719	320 – 1,039
719 – 320	1,039 – 320

2.

Use an inverse operation to check these calculations.

a)

									3	12									
		1	3	6	0				~~4~~	~~5~~	13	3							
	+	2	9	7	3			–	1	3	6	0							
		4	3	3	3				2	9	7	3							

b)

		8	2	6	4				5	1	2	2							
	–	3	1	4	2			+	3	1	4	2							
		5	1	2	2				8	2	6	4							

3.

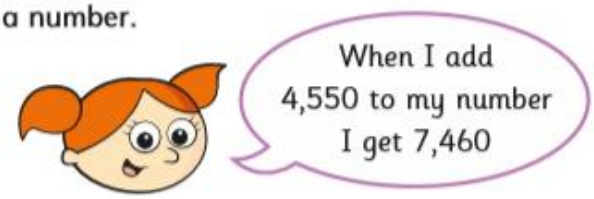

Alex thinks of a number.

What number did Alex start with? 2,910

4.

Complete the calculations.

Use inverse operations to check your answers.

a) 763 + 4,072 = 4, 835

b) 8,711 − 1,053 = 7,658

CHALLENGE

Eva has 2,756 marbles.