

Measure mass in grams


1 What is the mass of each object?

a)




The pencil has a mass of g.

b)




The teddy has a mass of g.

c)



The apple has a mass of g.


2 How many grams does the ruler weigh?



g

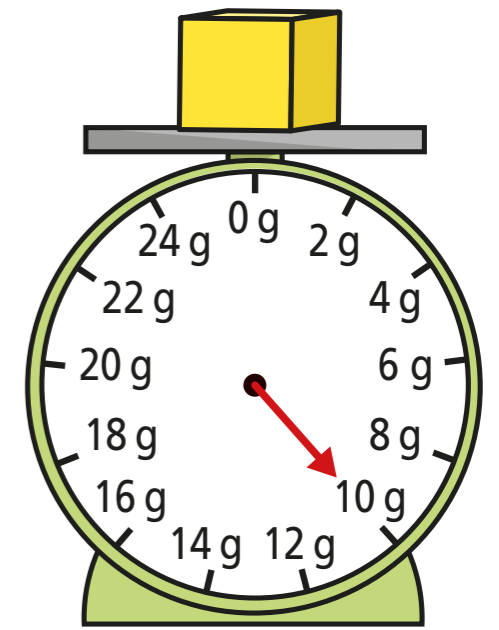
3 What is the mass of each 3D shape?

a)



g


b)



g


4 What is the mass of each piece of fruit?

a)



g

b)




g

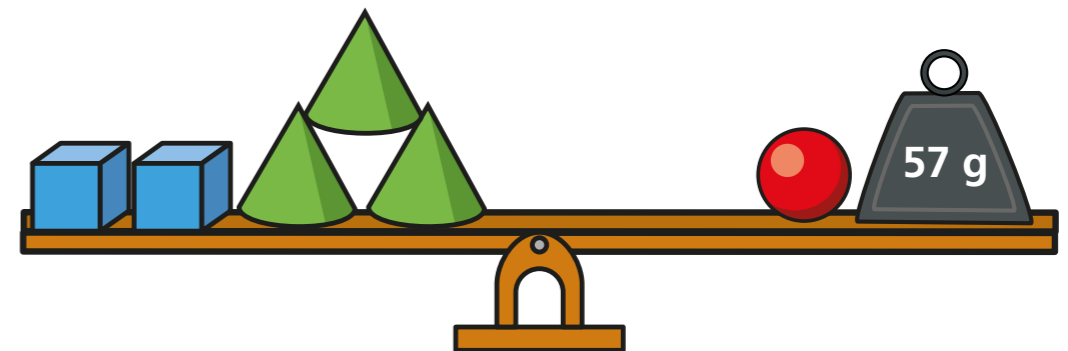
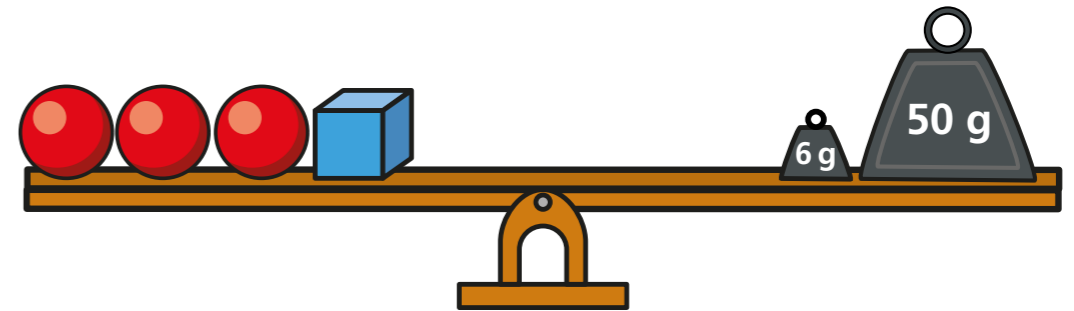
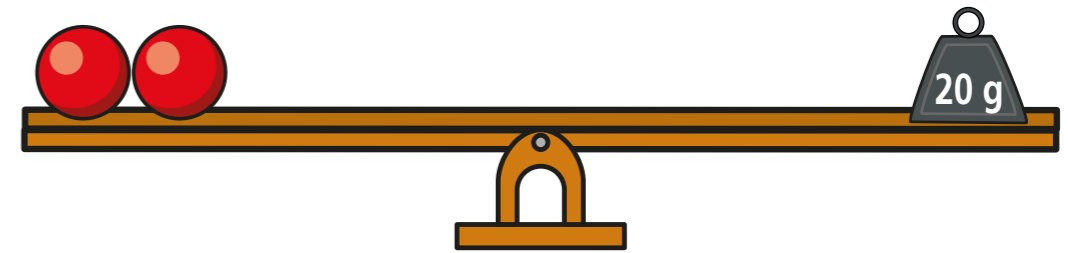
c) Which piece of fruit is heavier? _____


5 Estimate the mass of the apple.

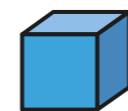
g




6 Work out the mass of each 3D shape.



 = g

 = g

 = g

How did you work them out? Talk to a partner.

